EXERCISE 56

1.

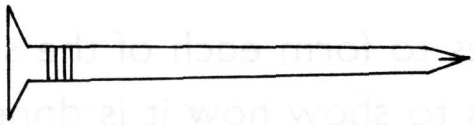

Draw a shorter nail.

2.

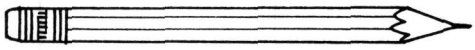

Draw a longer pencil.

3.

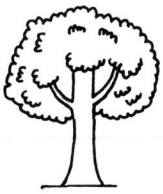

Draw a taller tree.

4.

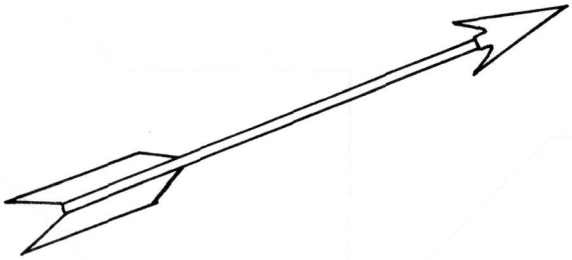

Draw a shorter arrow.

5.

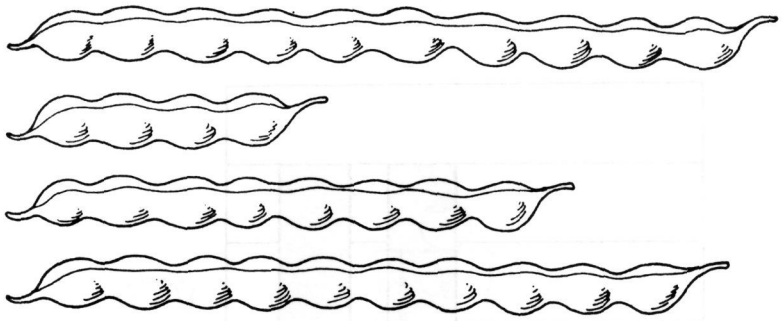

Color the longest bean.

6.

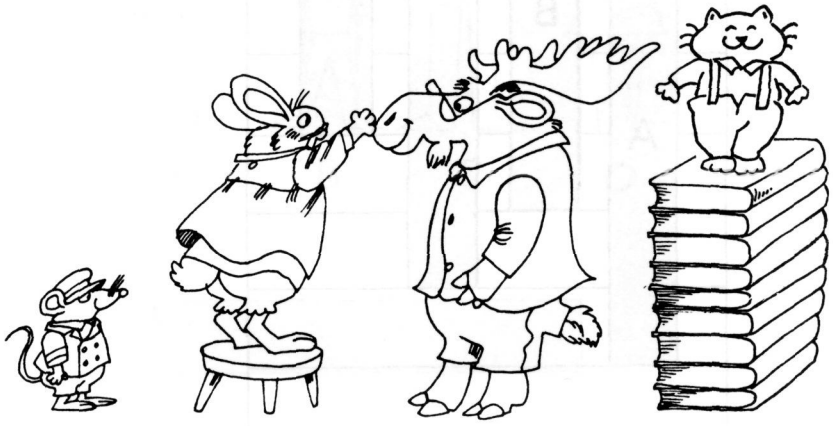

Color the tallest animal.

7.

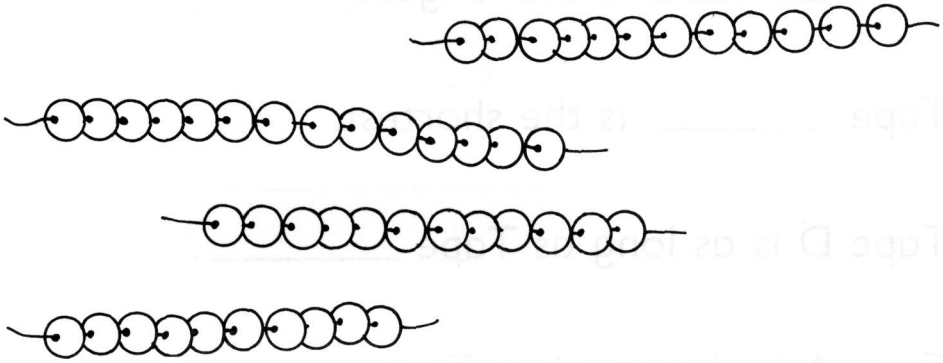

Color the shortest string of beads.

EXERCISE 57

1.

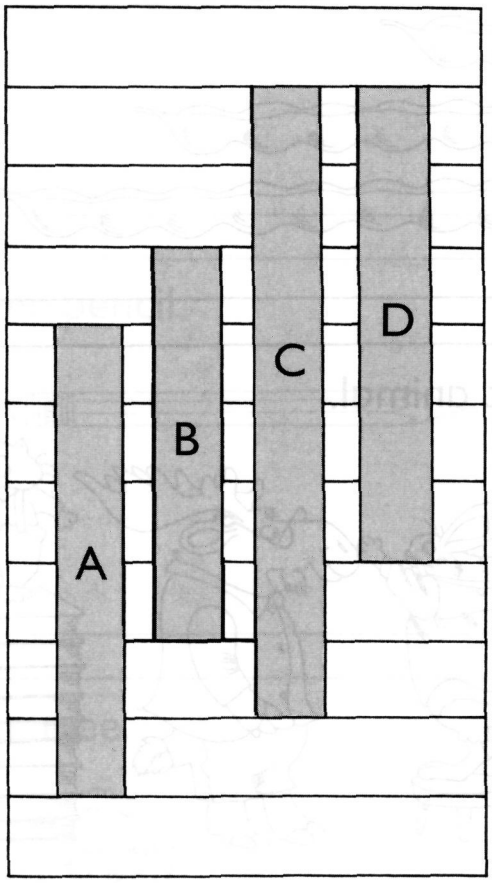

Fill in the blanks.

(a) Tape _____ is the longest.

(b) Tape _____ is the shortest.

(c) Tape D is as long as Tape _____.

(d) Tape A is shorter than Tape _____.

2.

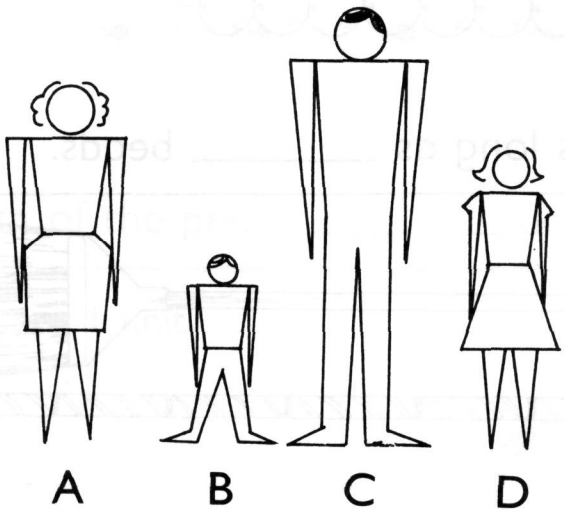

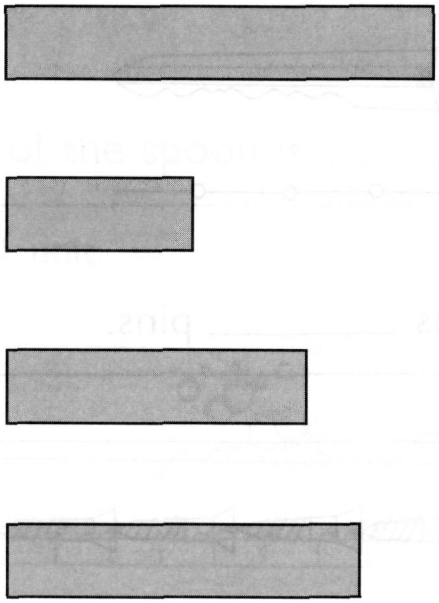

The paper tapes below measure the heights of the figures.
Write the letter of each figure on the correct paper tape.

EXERCISE 58

1. Fill in the blanks.

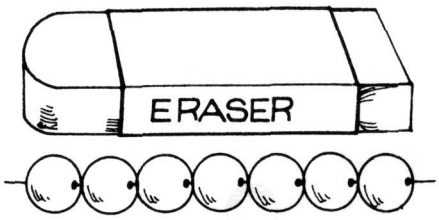

The eraser is as long as _____ beads.

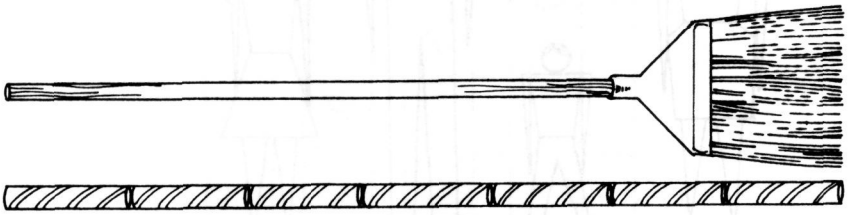

The broom is as long as _____ straws.

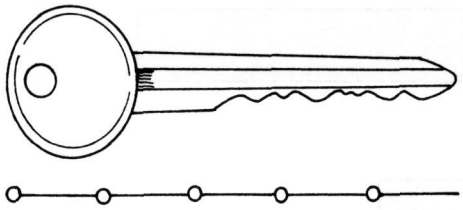

The key is as long as _____ pins.

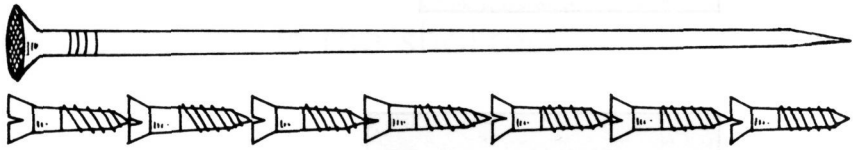

The nail is as long as _____ screws.

2. Fill in the blanks.

Use 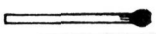 as 1 unit.

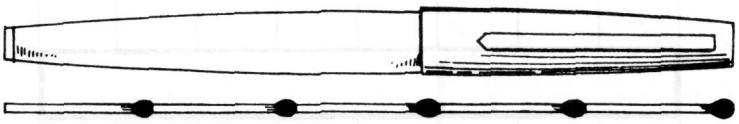

The length of the pen is _____ units.

Use 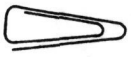 as 1 unit.

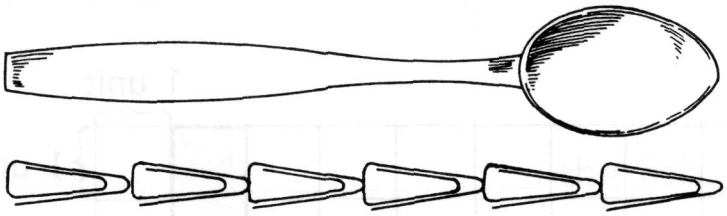

The length of the spoon is _____ units.

Use 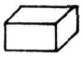 as 1 unit.

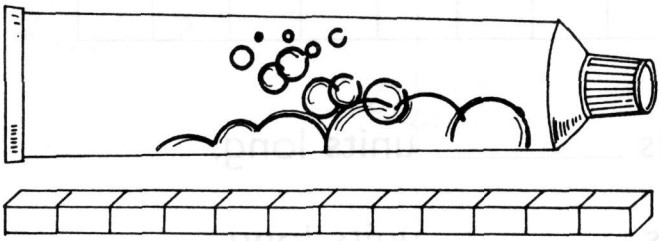

The length of the tube is _____ units.

3.

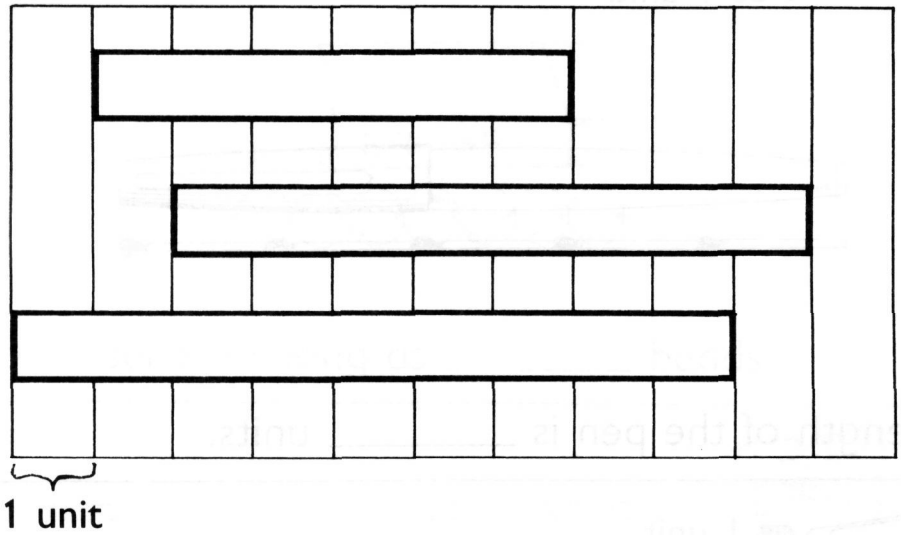

Color the tape which is 8 units long.

4.

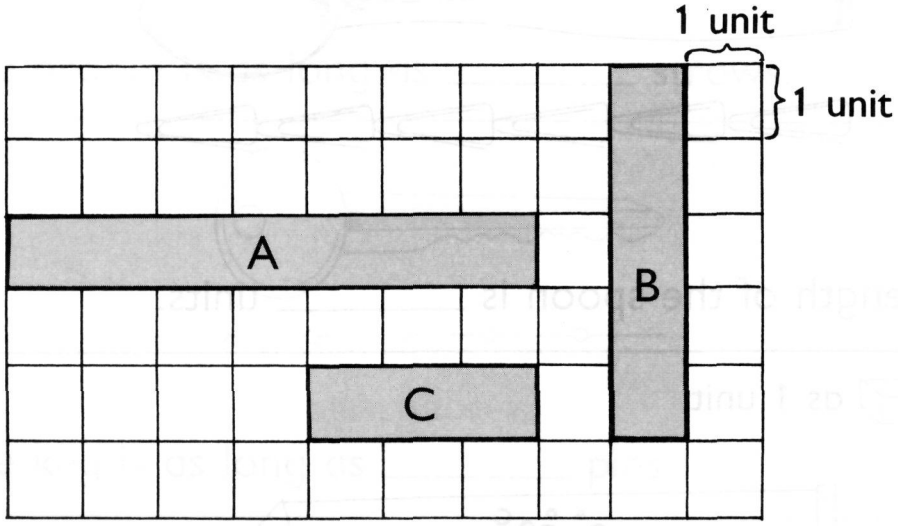

(a) Tape A is _____ units long.

(b) Tape B is _____ units long.

(c) Tape C is _____ units long.