EXERCISE 1

1. Write Yes or No.

(a)

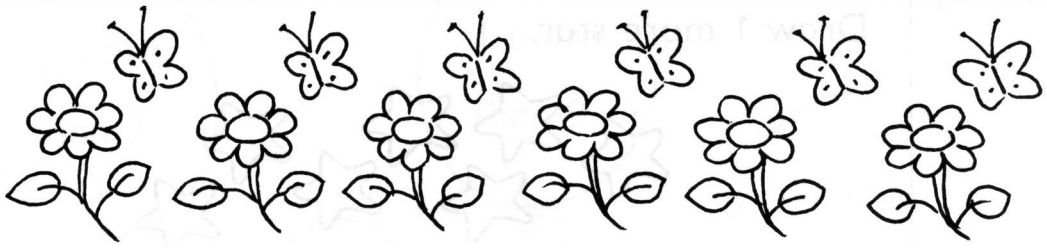

There are more butterflies than flowers.

(b)

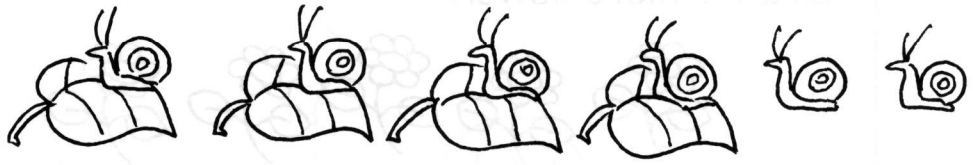

There are more snails than leaves.

(c)

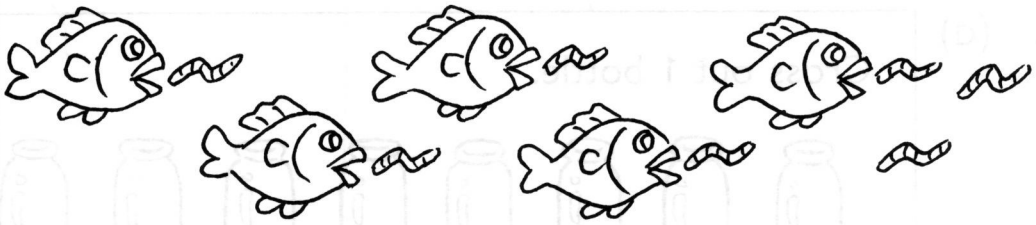

There are more worms than fish.

(d)

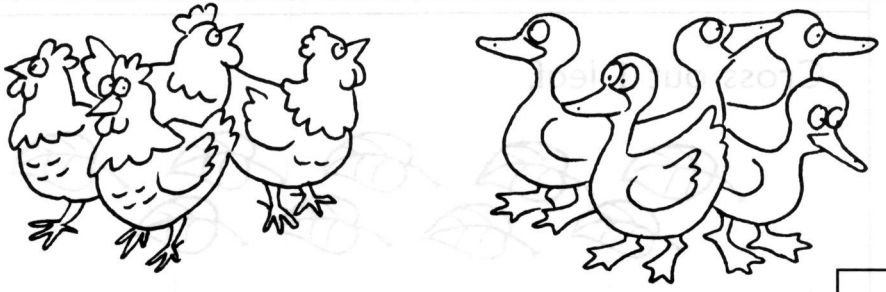

There are more chickens than ducks.

EXERCISE 2

1.

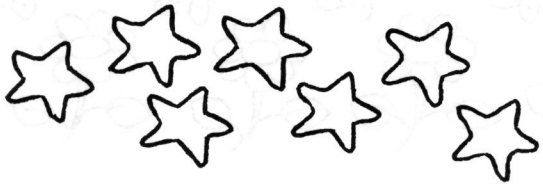

(a) Draw 1 more star.

1 more than 7 is _____.

(b)

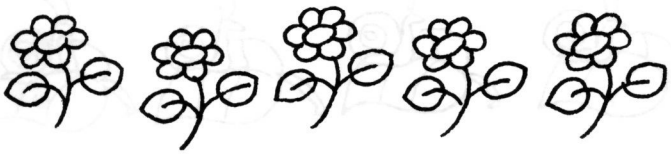

Draw 1 more flower.

1 more than 5 is _____.

2.

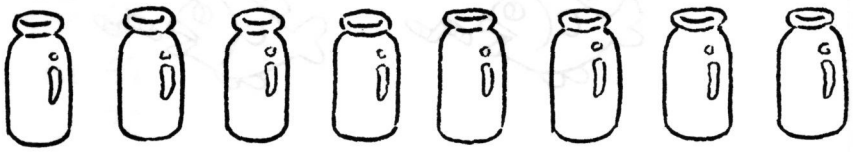

(a) Cross out 1 bottle.

1 less than 8 is _____.

(b)

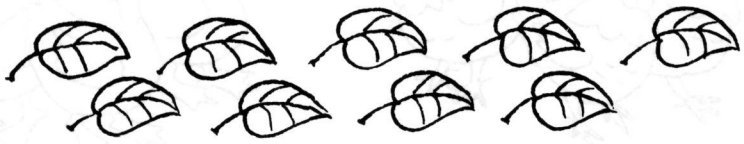

Cross out 1 leaf.

1 less than 9 is _____.

3.

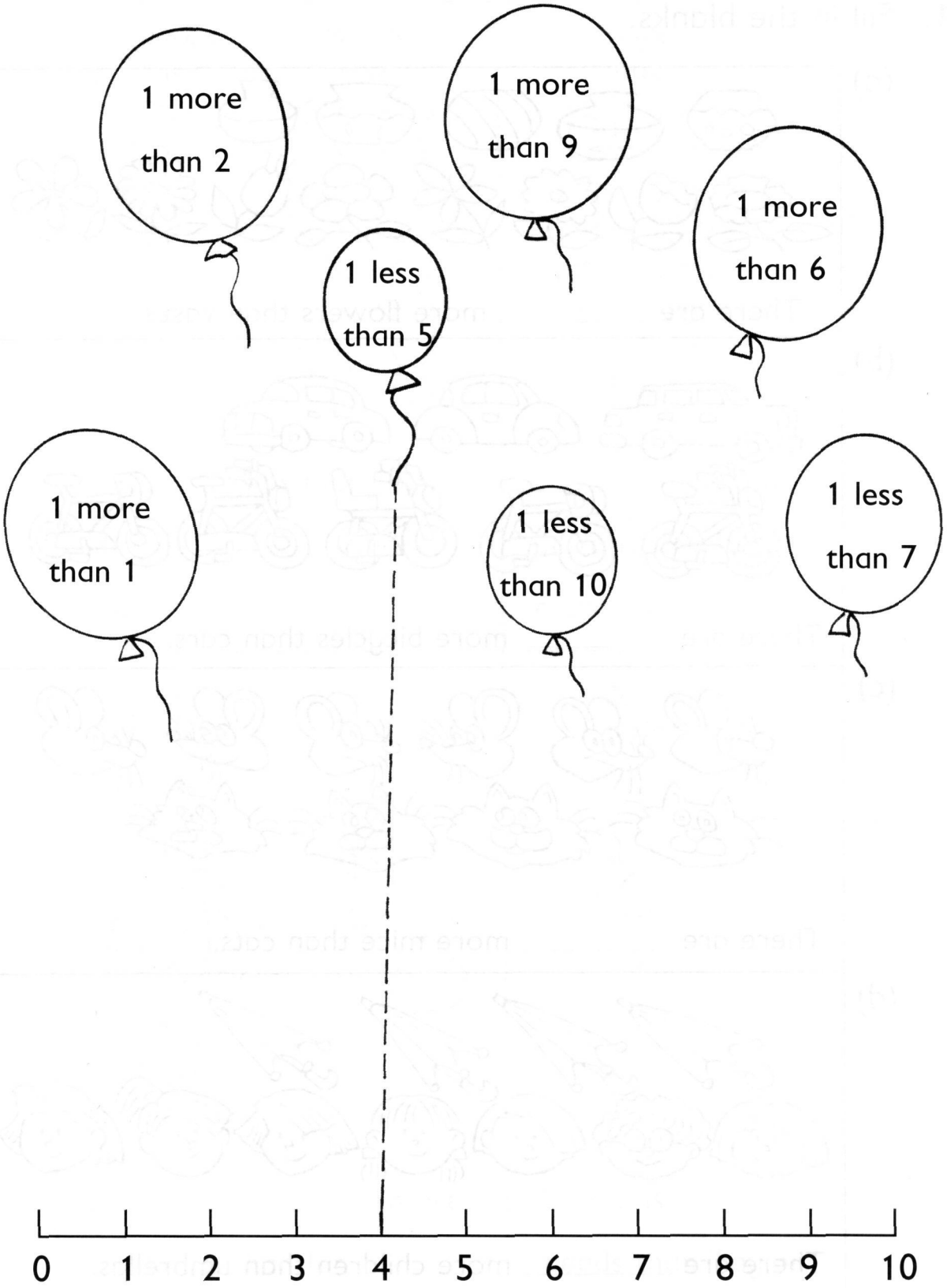

Join each balloon to the correct answer.

EXERCISE 3

1. Fill in the blanks.

(a)

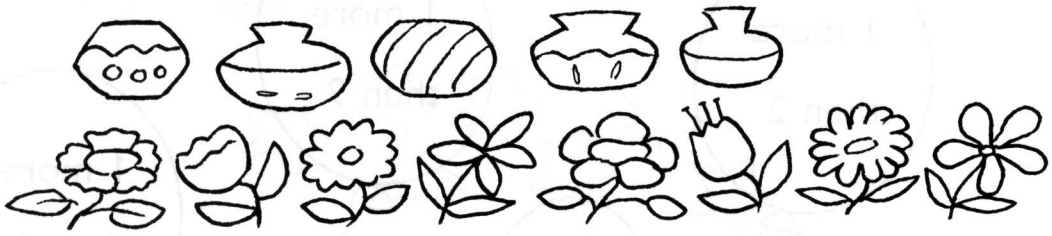

There are _____ more flowers than vases.

(b)

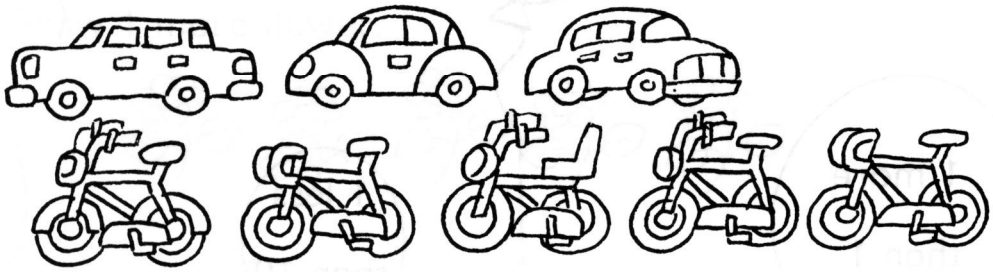

There are _____ more bicycles than cars.

(c)

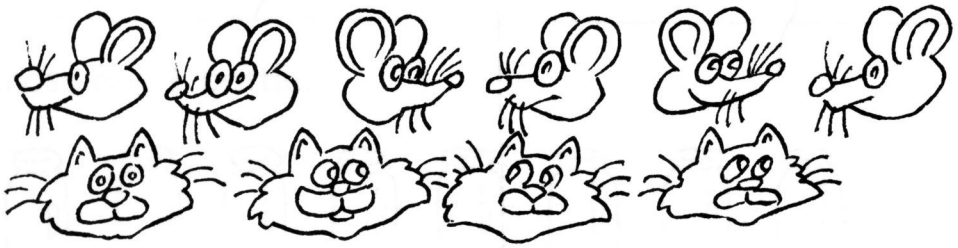

There are _____ more mice than cats.

(d)

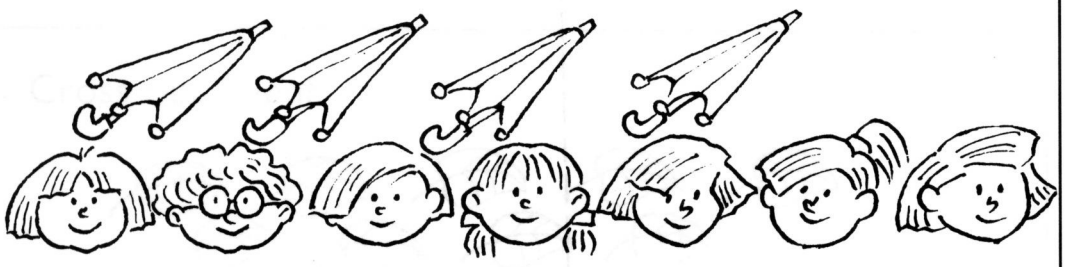

There are _____ more children than umbrellas.

2. Fill in the blanks.

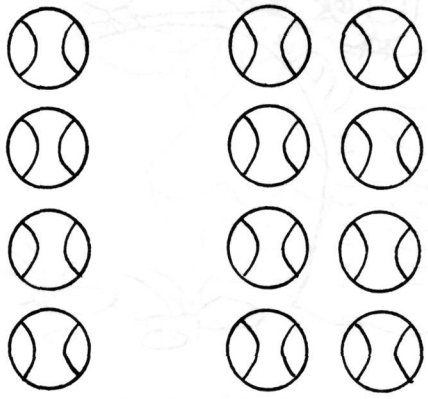

Matthew's balls | Peter's balls

_____ has more balls.

He has _____ more balls.

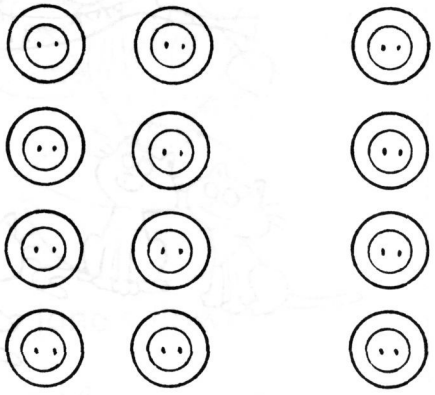

Lily's buttons | Dani's buttons

_____ has more buttons. She has _____ more buttons.

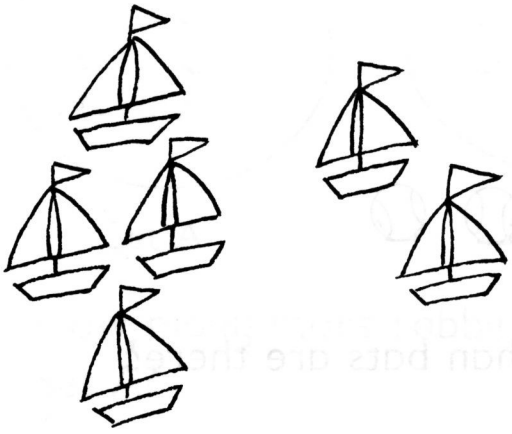

Ryan's toy boats | Ian's toy boats

Ryan has _____ more toy boats than Ian.

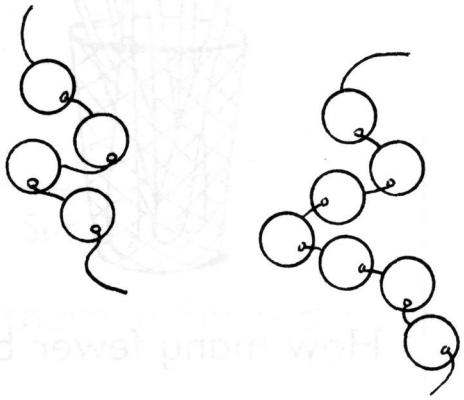

Sara's beads | Taylor's beads

Sara has _____ fewer beads than Taylor.

EXERCISE 4

1.

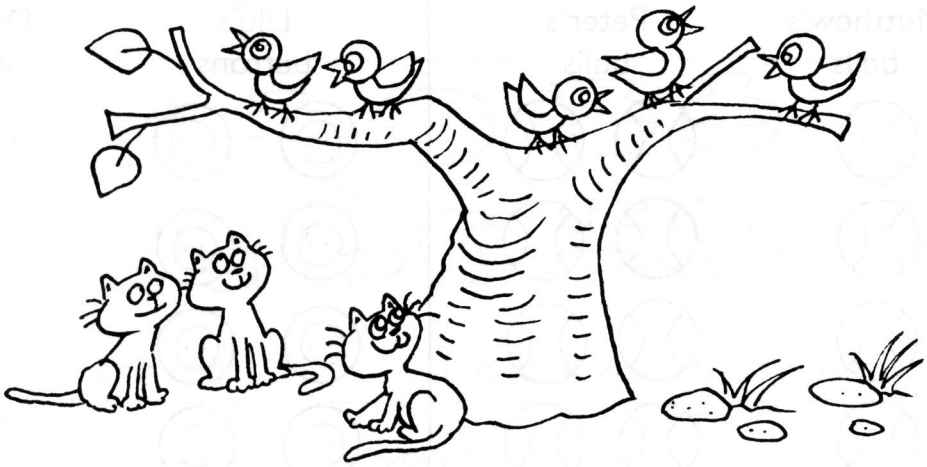

How many more birds than cats are there?

5 – 3 = ☐

There are ☐ more birds than cats.

2.

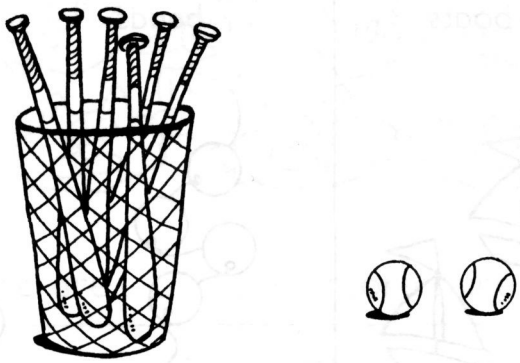

How many fewer balls than bats are there?

6 – 2 = ☐

There are ☐ fewer balls than bats.

3.

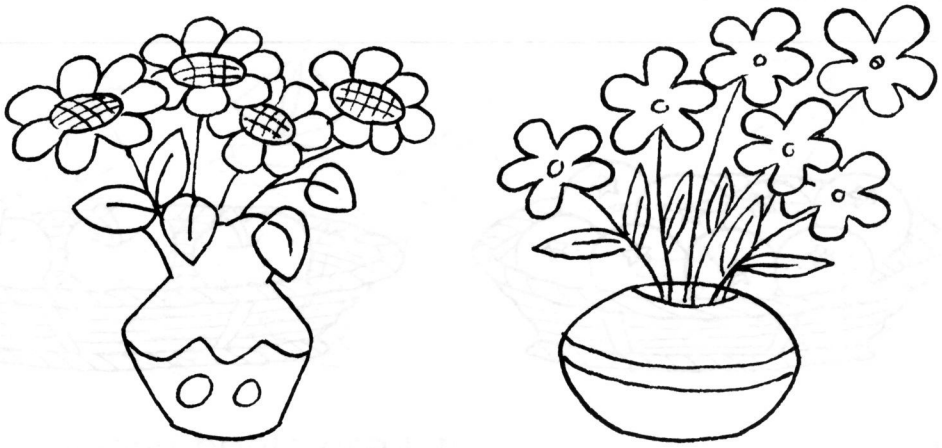

Mary's flowers Jane's flowers

How many fewer flowers does Mary have than Jane?

6 – 4 = ☐

Mary has ☐ fewer flowers than Jane.

4.

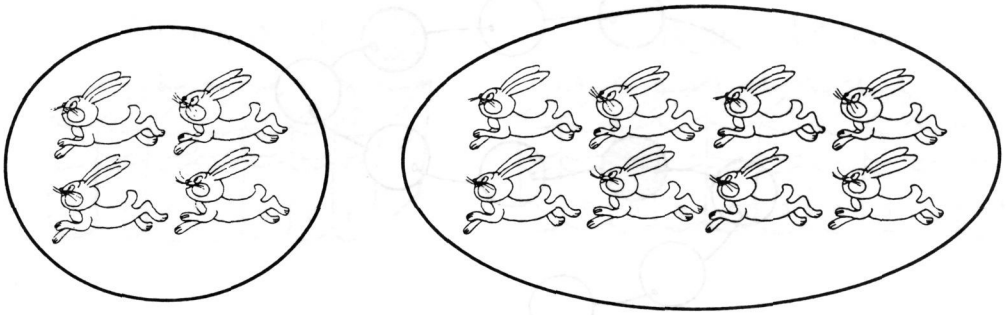

Set A Set B

How many more rabbits are there in Set B than in Set A?

8 – 4 = ☐

There are ☐ more rabbits in Set B than in Set A.

EXERCISE 5

1.

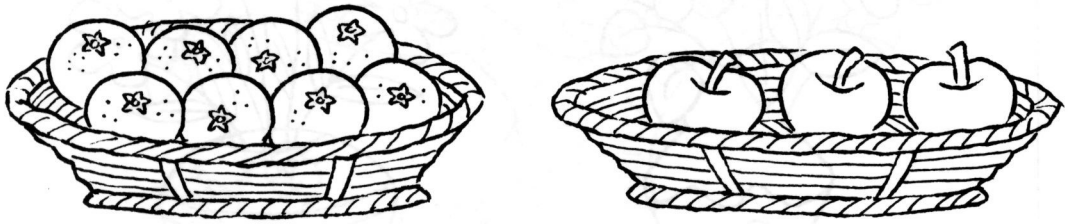

How many more oranges than apples are there?

8 – 3 = ☐

There are ☐ more oranges than apples.

2.

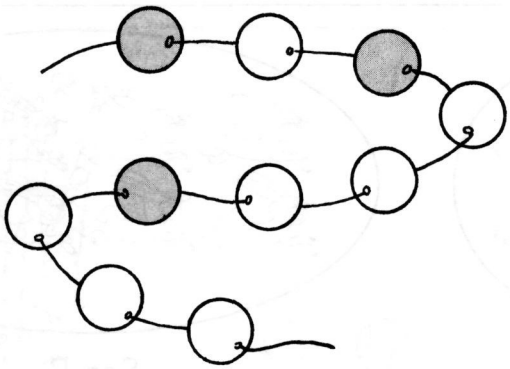

How many beads are there altogether?

3 + 7 = ☐

There are ☐ beads altogether.

3.

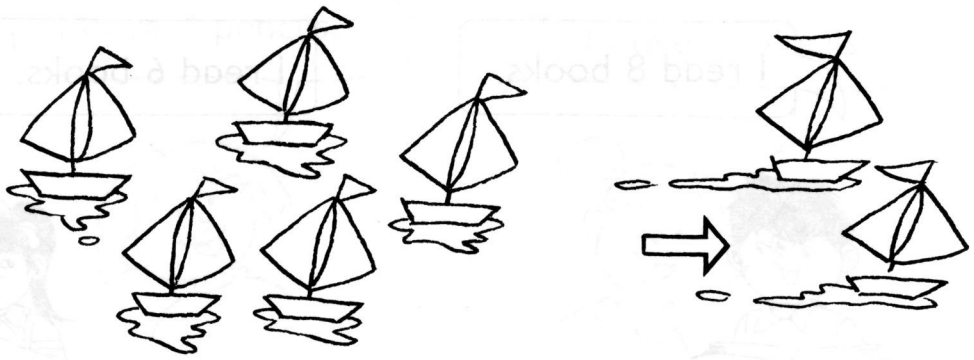

How many boats are left?

7 ◯ 2 = ☐

☐ boats are left.

4.

Dani's books

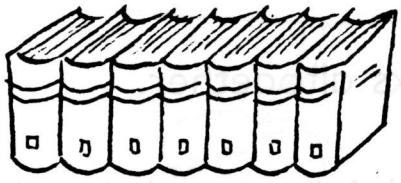

Ryan's books

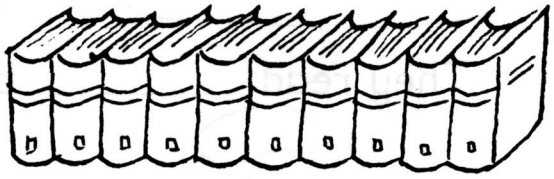

How many fewer books does Dani have than Ryan?

10 ◯ 7 = ☐

Dani has ☐ fewer books than Ryan.

EXERCISE 6

1.

I read 8 books.

I read 6 books.

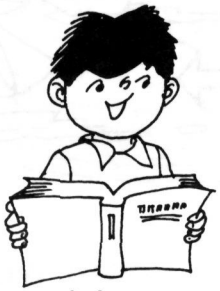

Adam

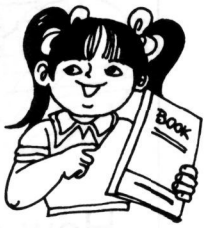

Haley

(a)

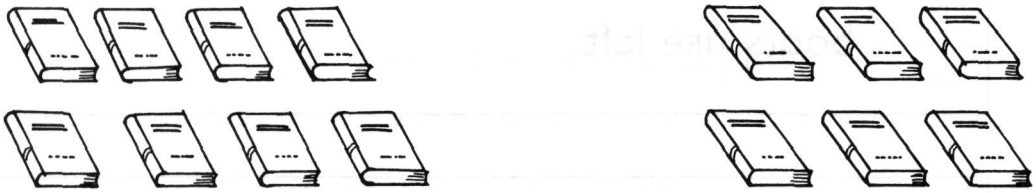

How many books did they read altogether?

□ ○ □ = □

They read _____ books altogether.

(b) How many more books did Adam read than Haley?

Adam	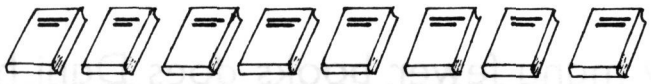
Haley	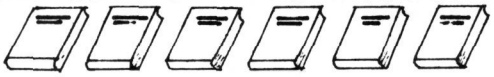

□ ○ □ = □

Adam read _____ more books than Haley.

2.

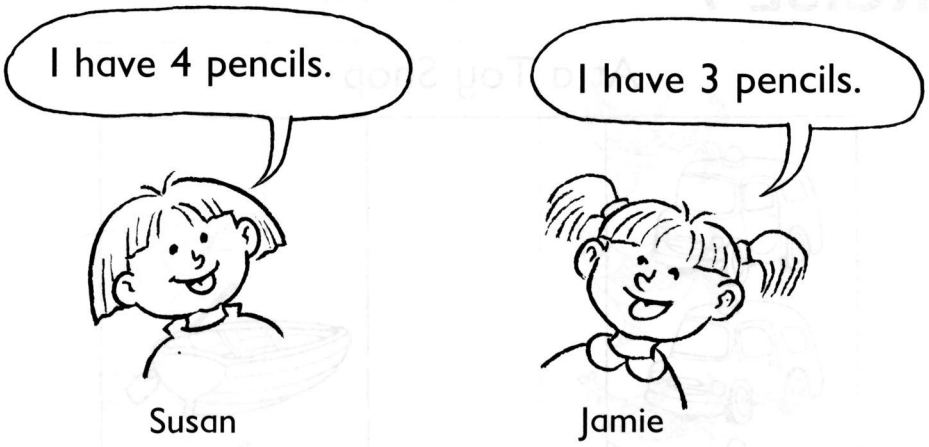

How many pencils do they have altogether?

☐ ○ ☐ = ☐

They have ☐ pencils altogether.

3.

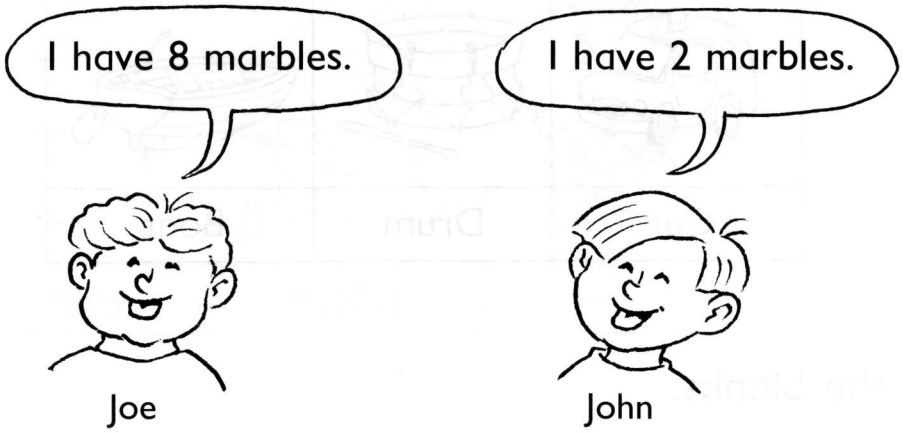

How many more marbles does Joe have than John?

☐ ○ ☐ = ☐

Joe has ☐ more marbles than John.