EXERCISE 67

1.

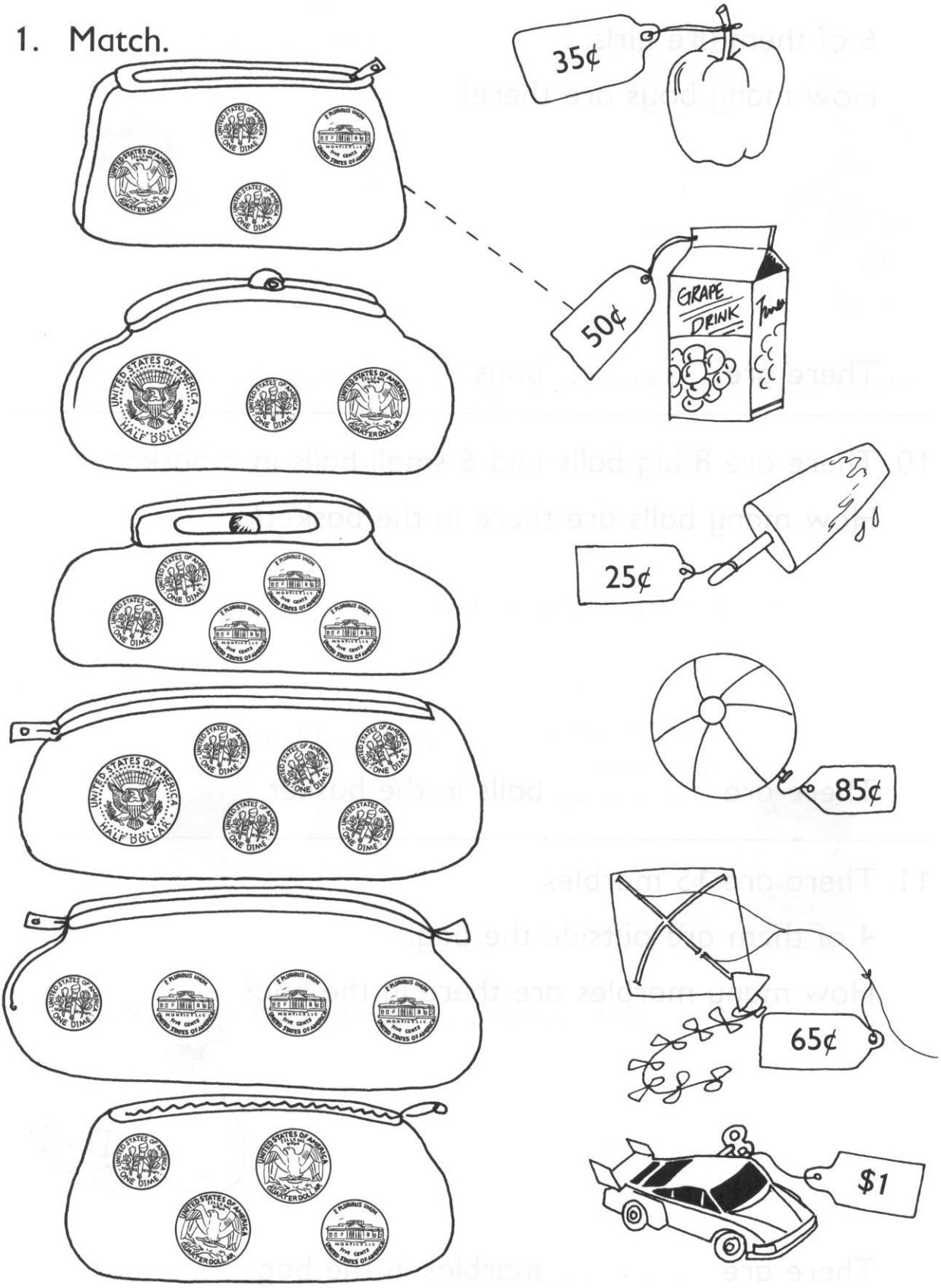

Match.

2.

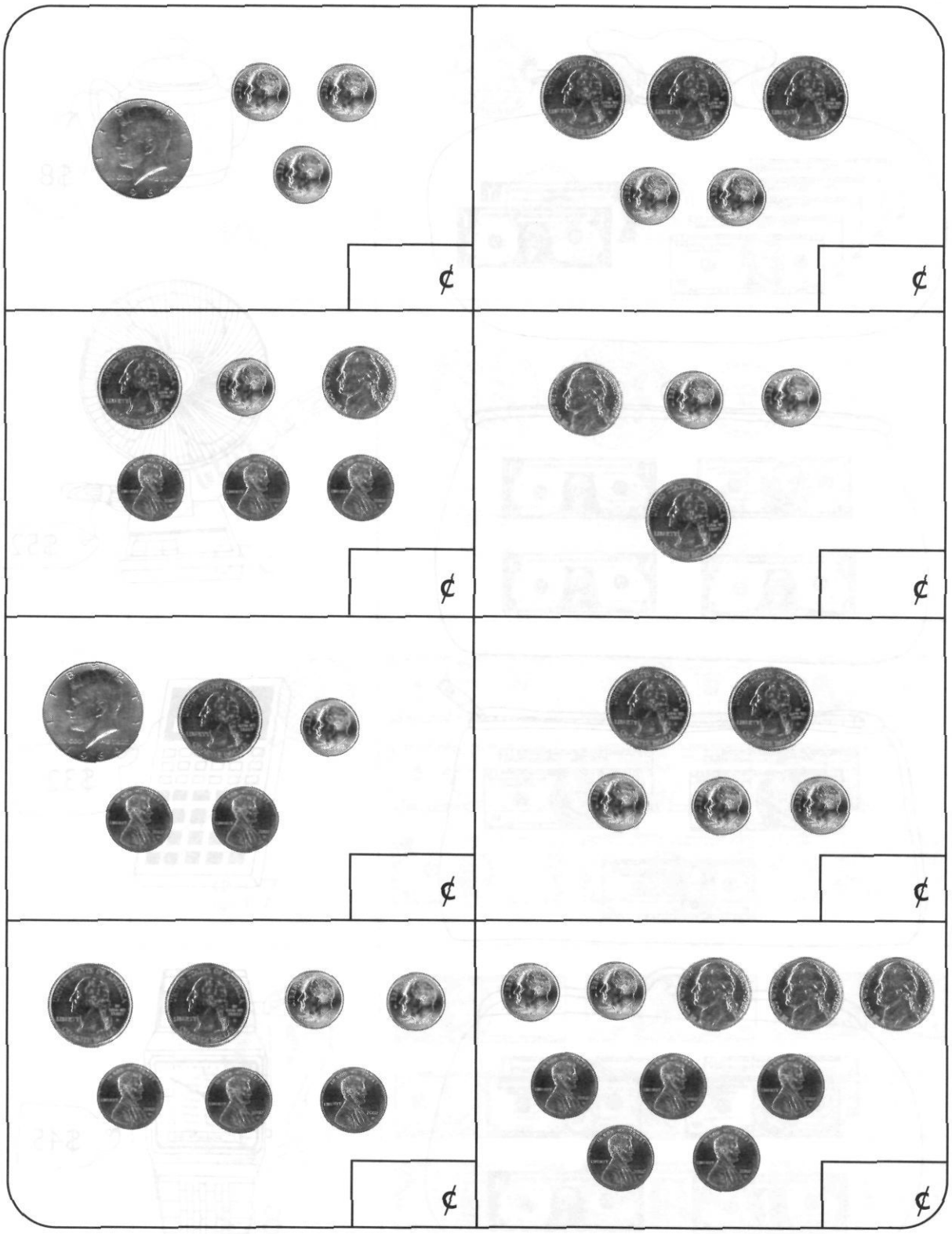

How much money is there in each set of coins?

EXERCISE 68

1.

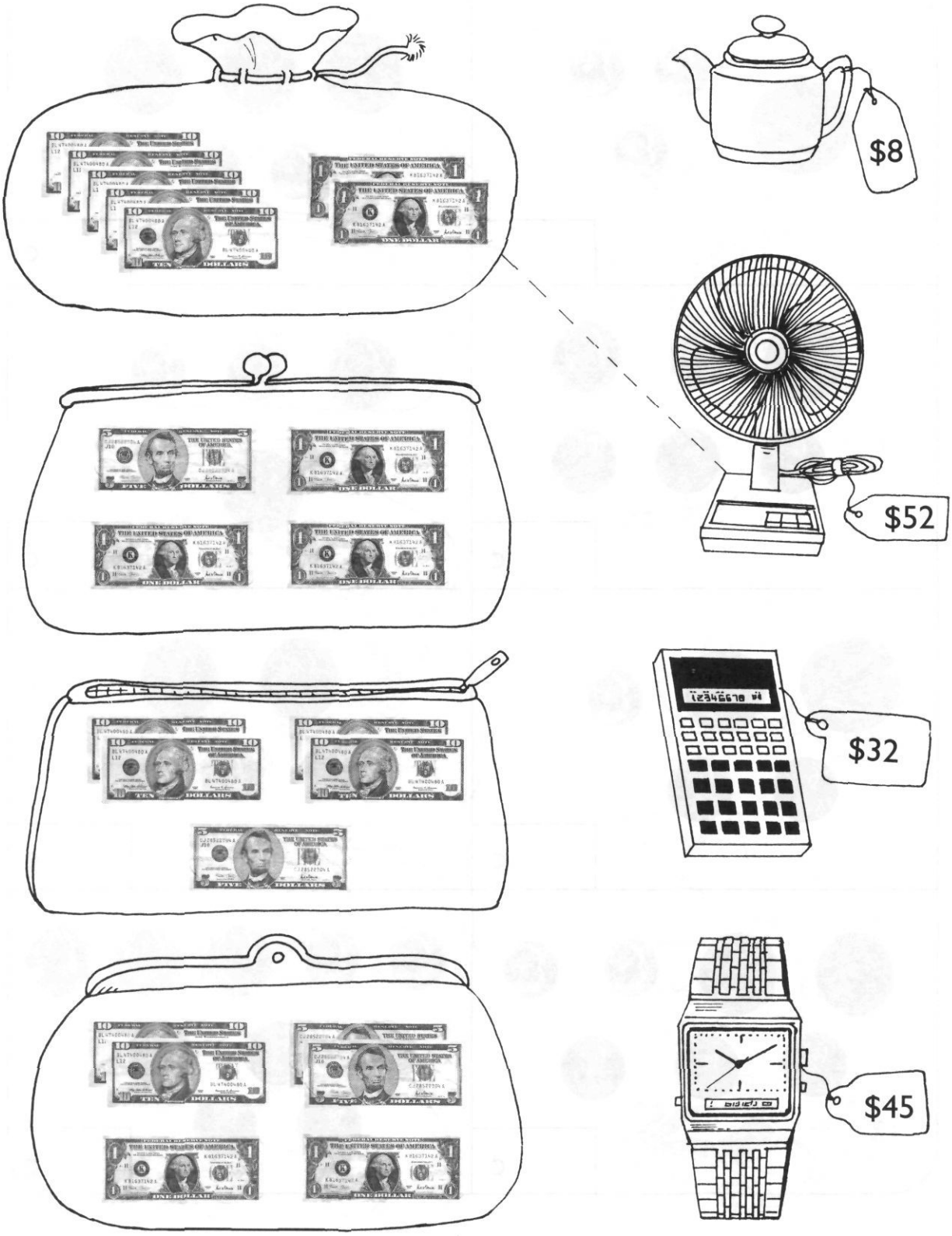

Match.

2. Color the correct amount of money.

(a)

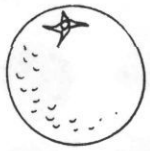

40¢

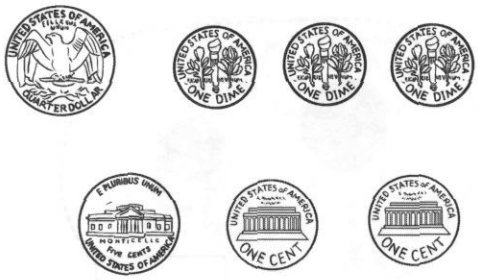

(b)

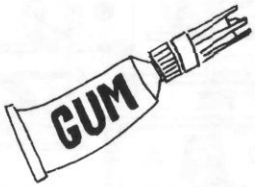

85¢

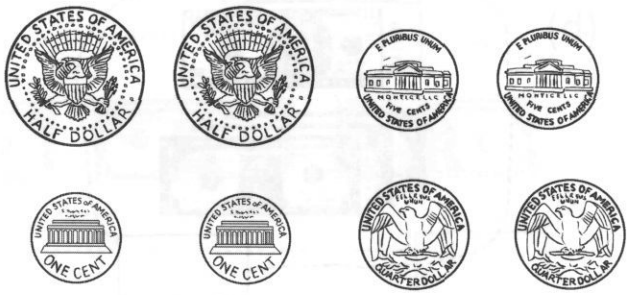

(c)

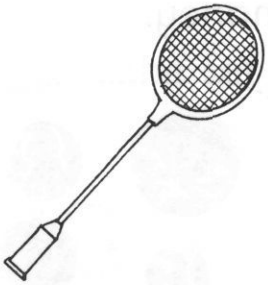

$17

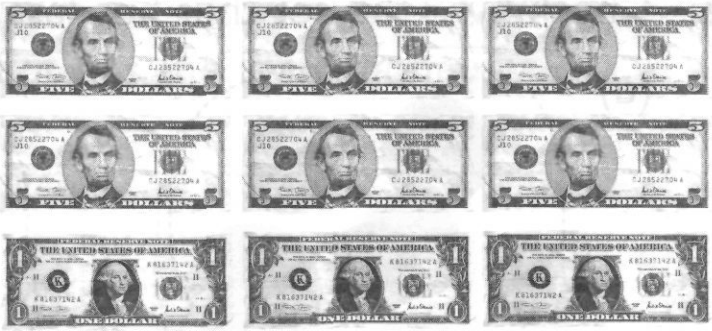

(d)

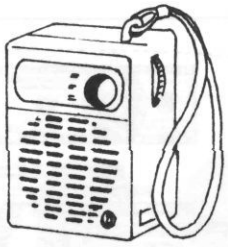

$28

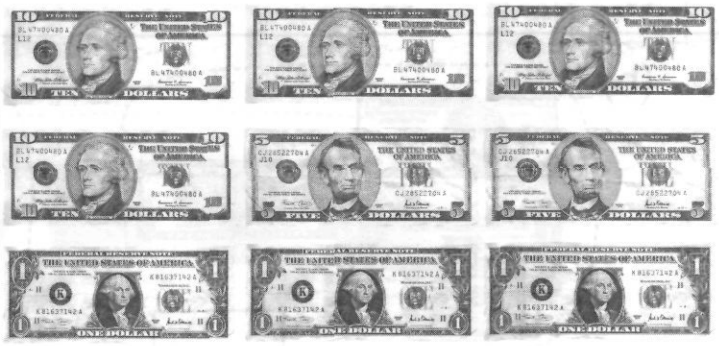