EXERCISE 7

1.

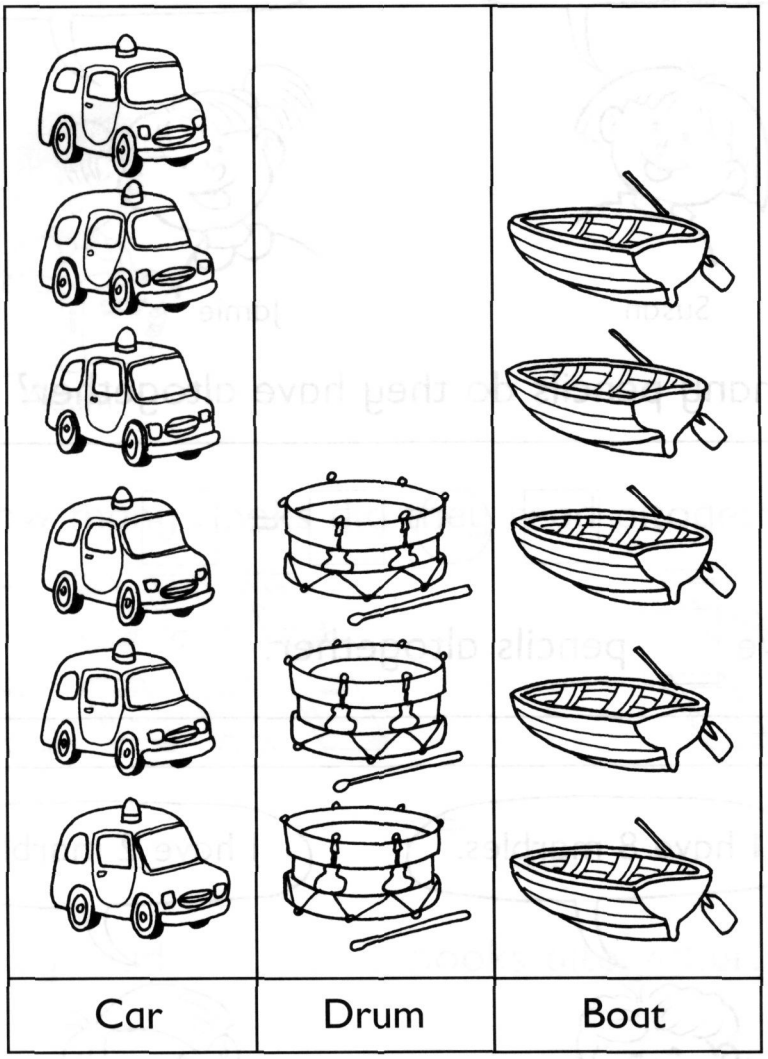

At a Toy Shop

Fill in the blanks.

(a) There are _____ cars.

(b) There are _____ drums.

(c) There are _____ boats.

(d) There are _____ toys altogether.

(e) There are _____ more boats than drums.

2.

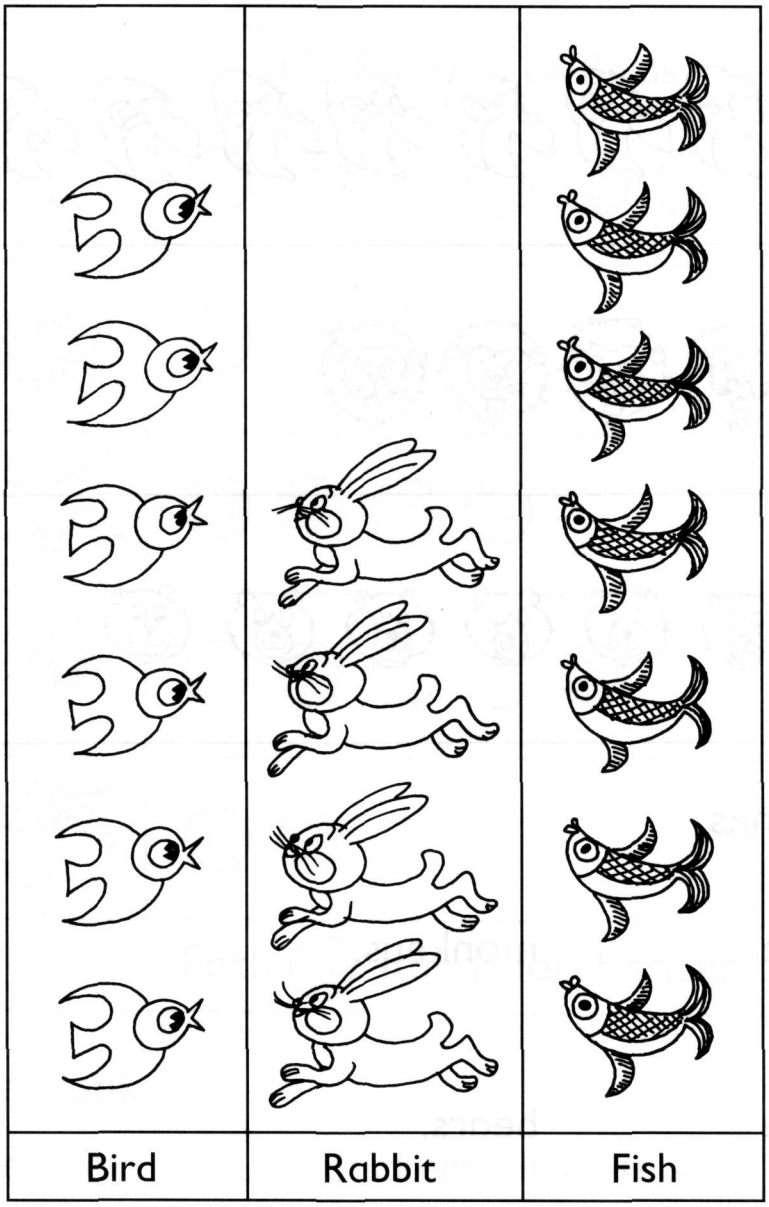

Raju's Pets

Fill in the blanks.

(a) Raju has _____ rabbits.

(b) He has _____ birds.

(c) He has _____ more fish than rabbits.

(d) He has _____ fewer rabbits than birds.

3. At the Zoo

Monkey	
Lion	
Bear	

Fill in the blanks.

(a) There are _____ monkeys.

(b) There are _____ bears.

(c) There are _____ more monkeys than bears.

(d) There are _____ fewer lions than bears.

(e) There are _____ animals altogether.

EXERCISE 8

1.

My Stickers of Birds	
Owl	
Peacock	
Parrot	
Swan	
Eagle	
Each stands for 1 sticker.	

Fill in the blanks.

(a) There are _____ stickers altogether.

(b) There are _____ stickers of swans.

(c) There are _____ more stickers of owls than of parrots.

(d) There are _____ fewer stickers of eagles than of swans.

(e) The number of stickers of _____ is the greatest.

(f) The number of stickers of _____ is the smallest.

2.

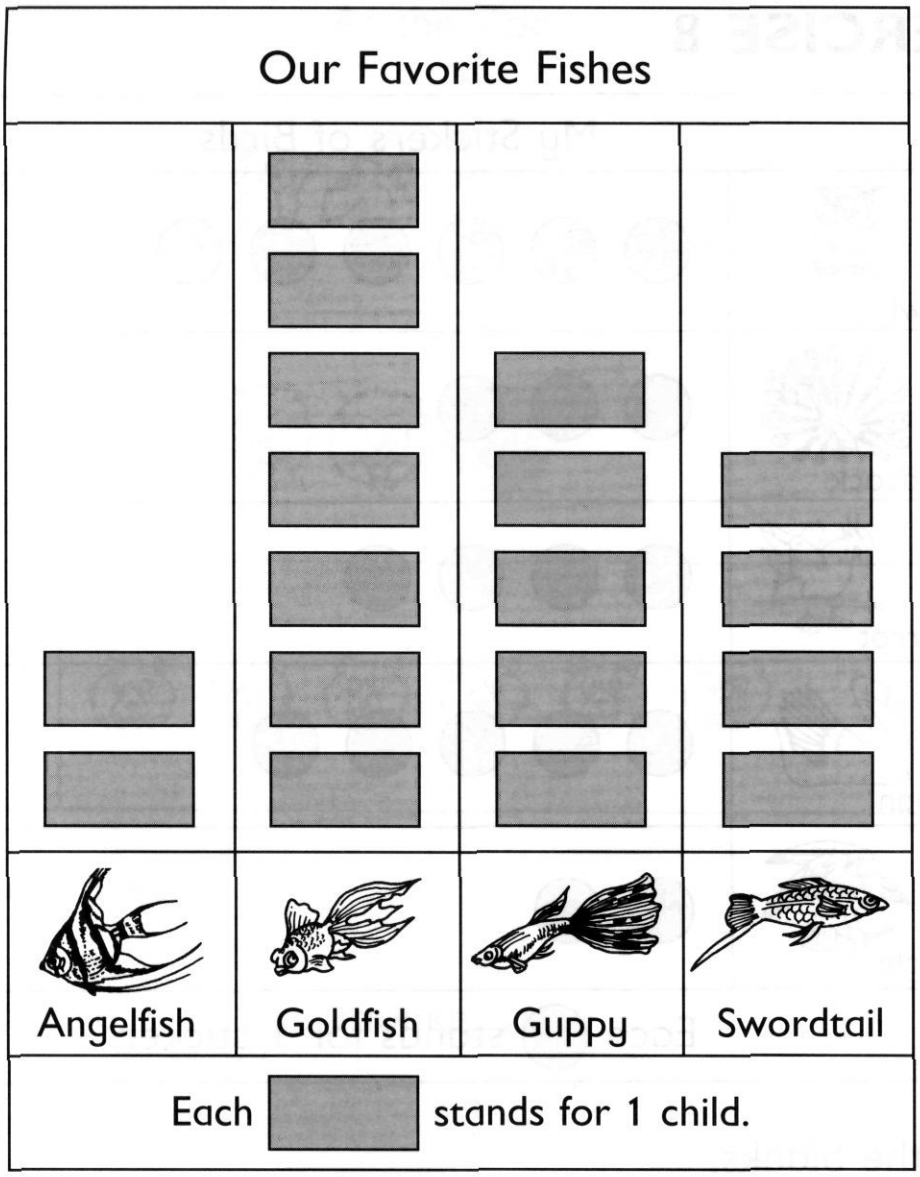

Fill in the blanks.

(a) _____ children like goldfish best.

(b) _____ children like swordtails best.

(c) _____ more children like guppies than angelfish.

(d) _____ fewer children like swordtails than goldfish.

(e) The least popular fish is _____.

(f) The most popular fish is _____.

EXERCISE 9

1.

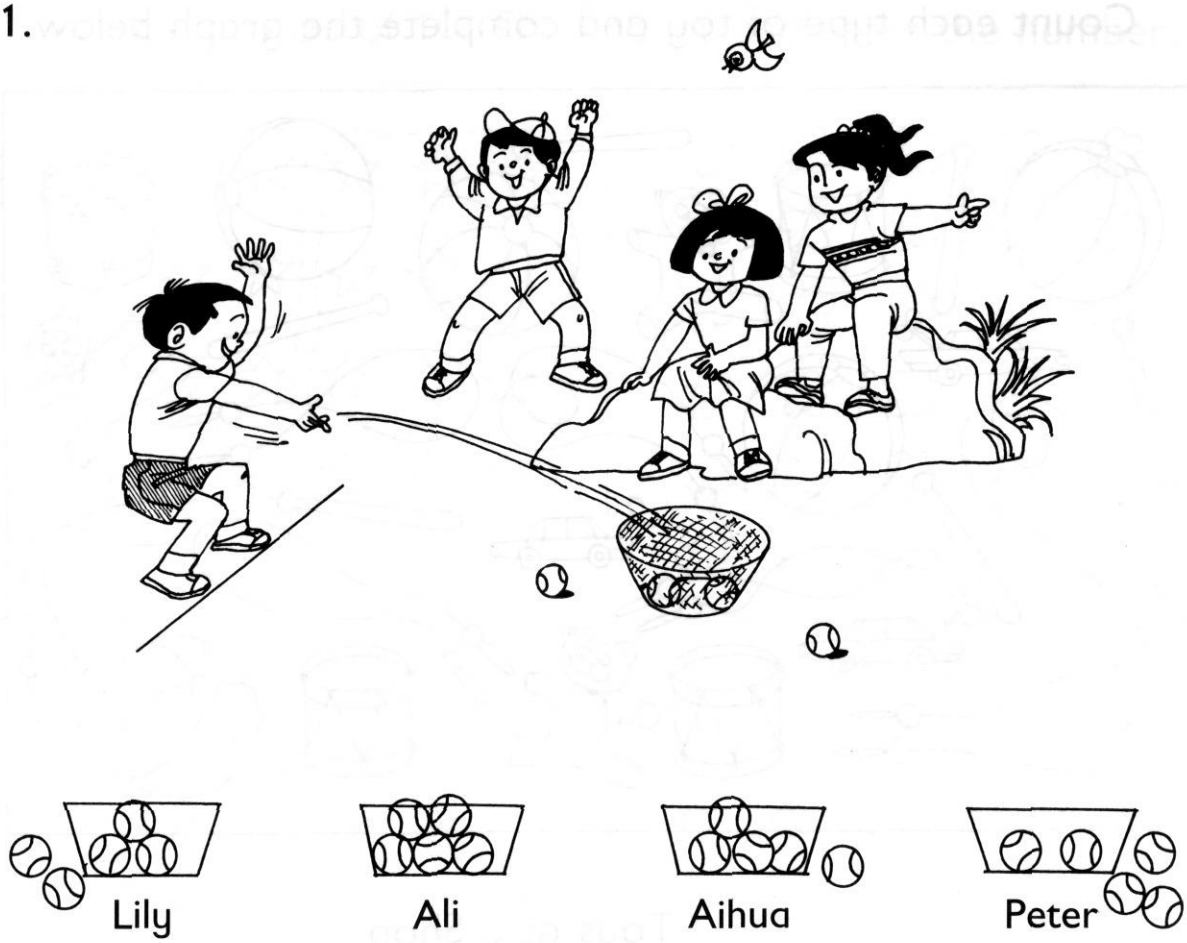

Count the balls in each basket.

Then complete this graph.

Lily							
Ali							
Aihua							
Peter							

2.

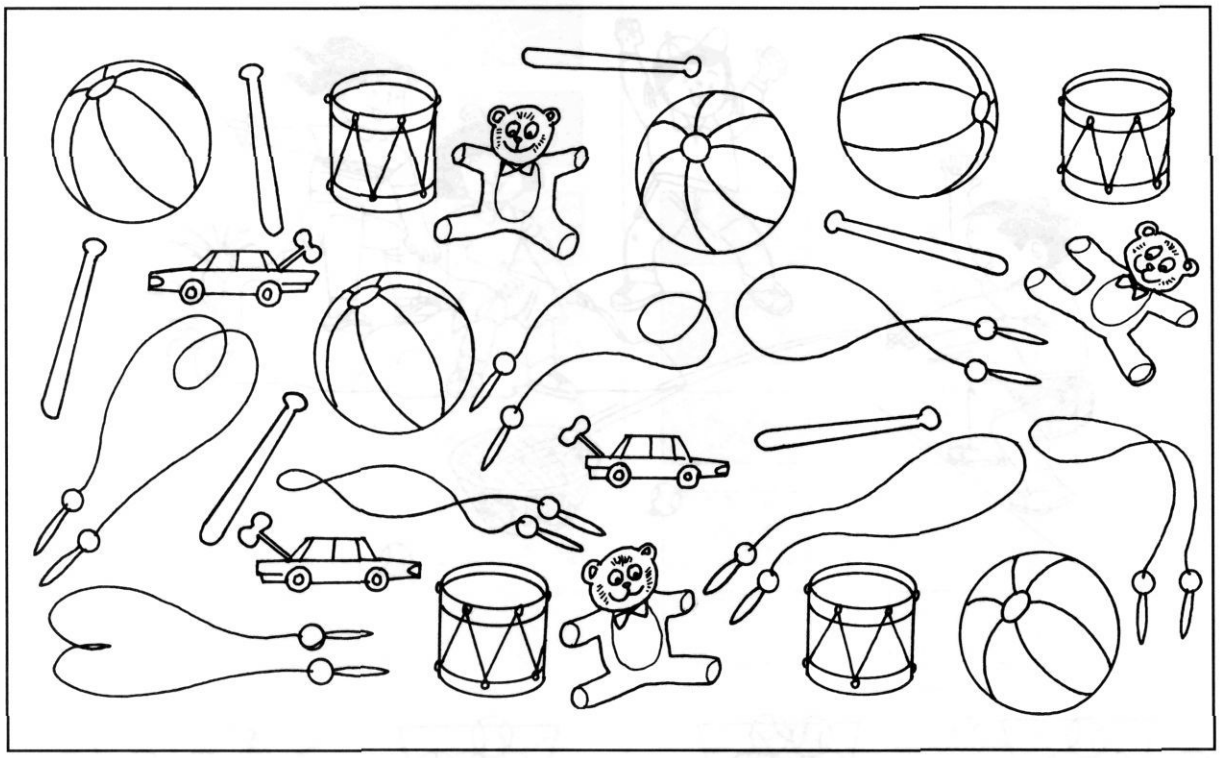

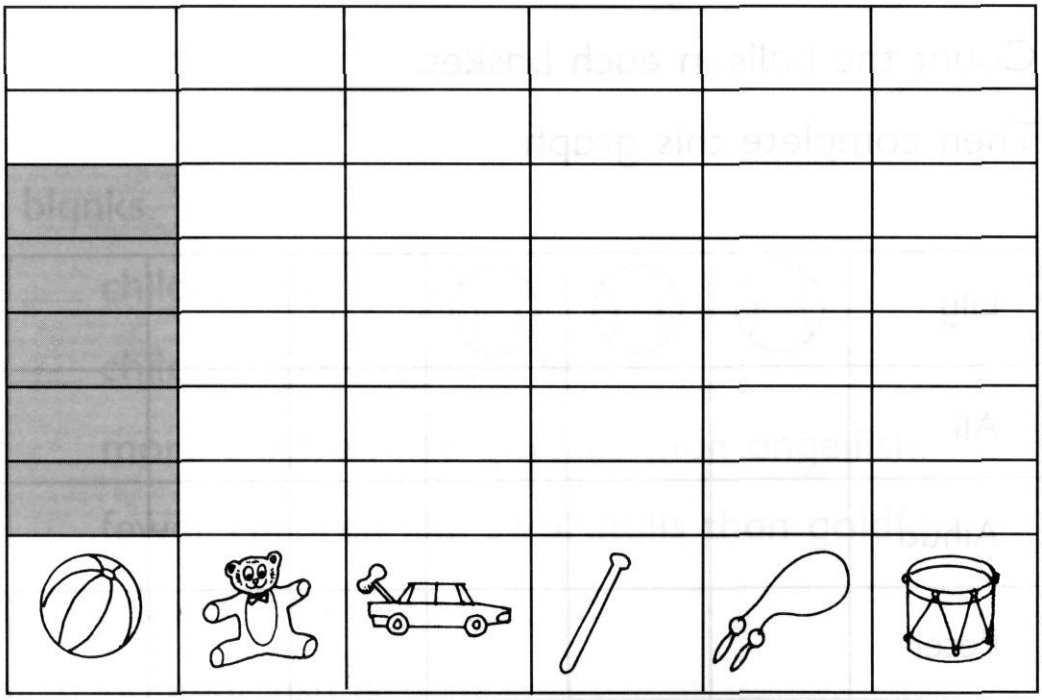

The picture shows the toys in a shop.

Count each type of toy and complete the graph below.

Toys at a Shop

Number of Toys