EXERCISE 10

1.

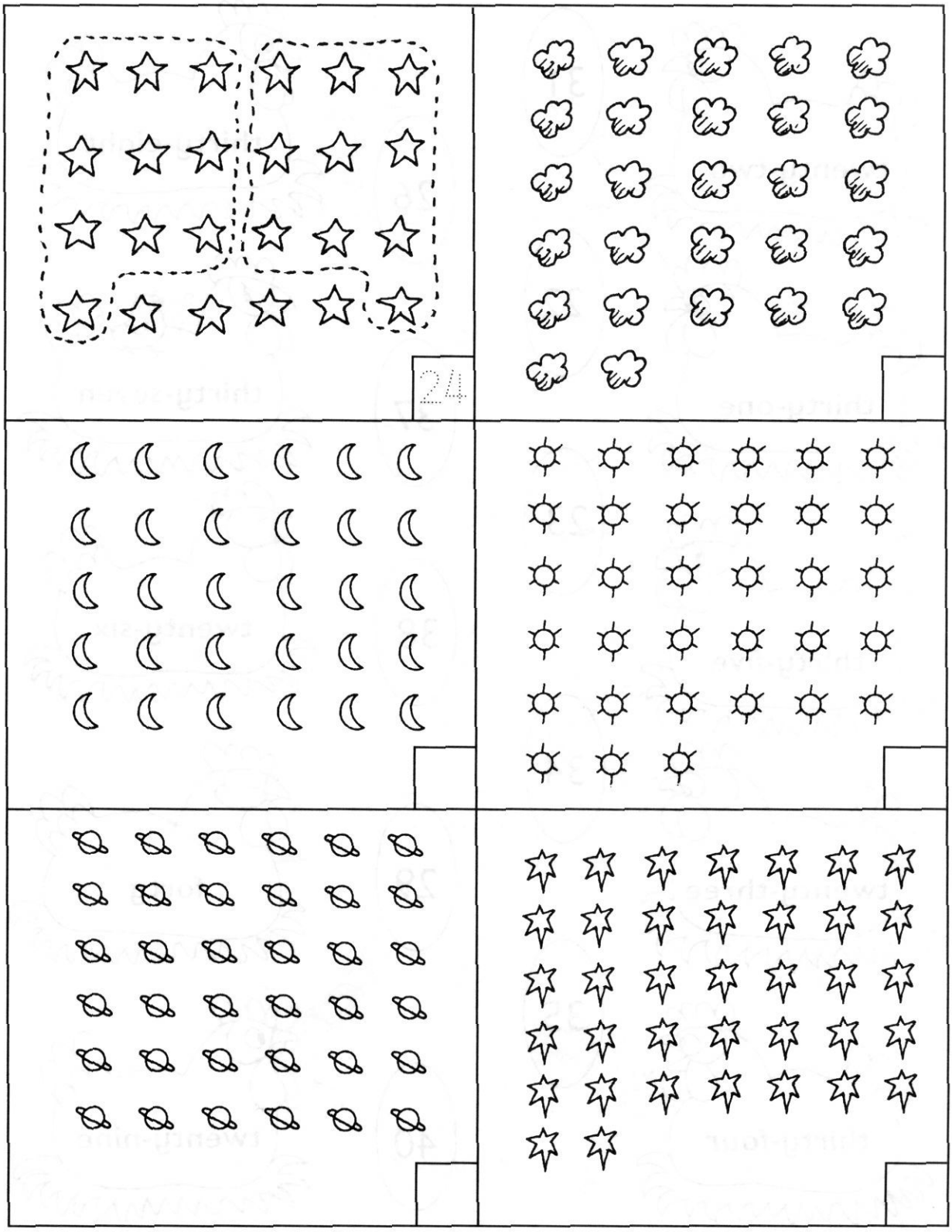

Circle groups of 10. Then count and write the number.

EXERCISE 11

1.

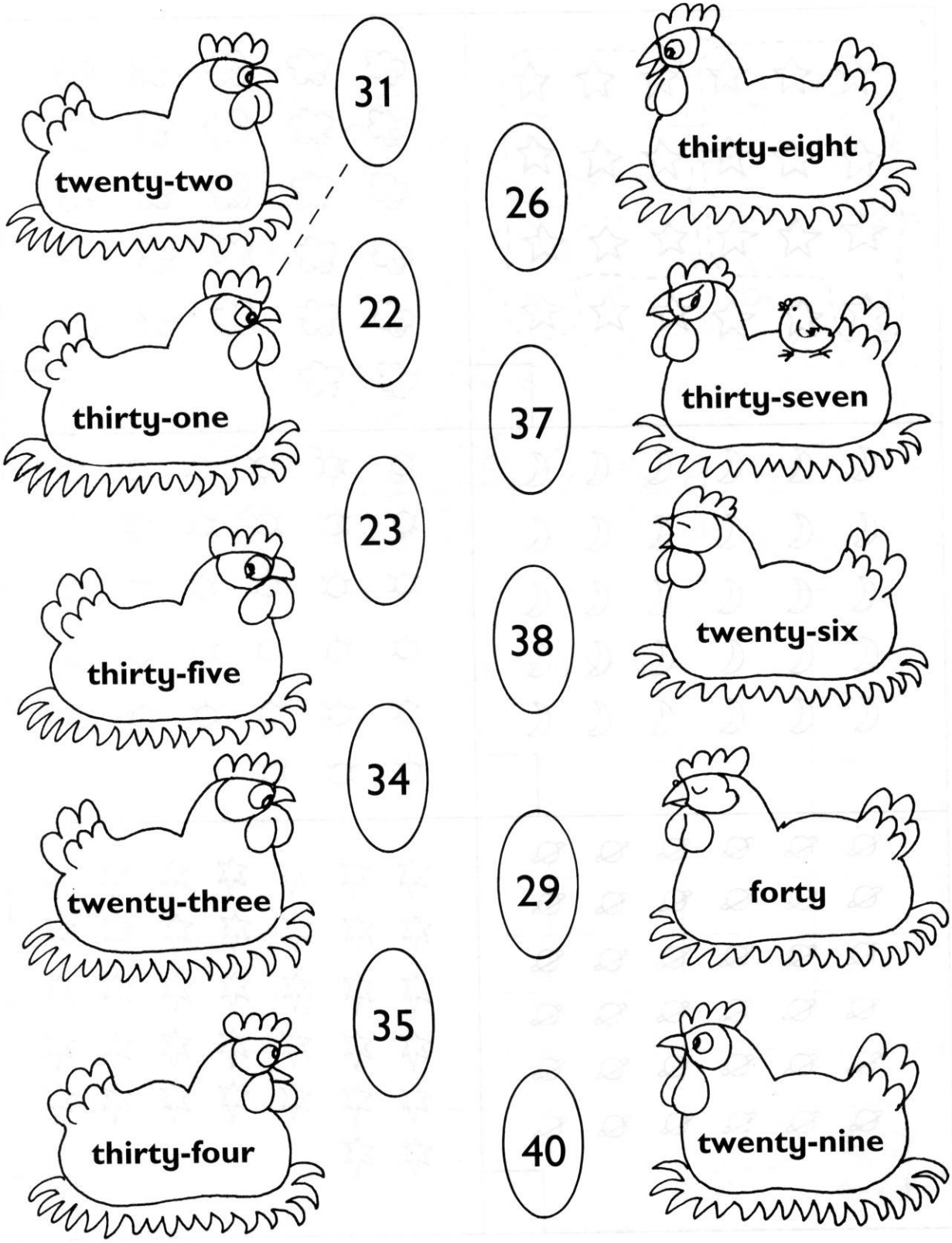

Match.

2.

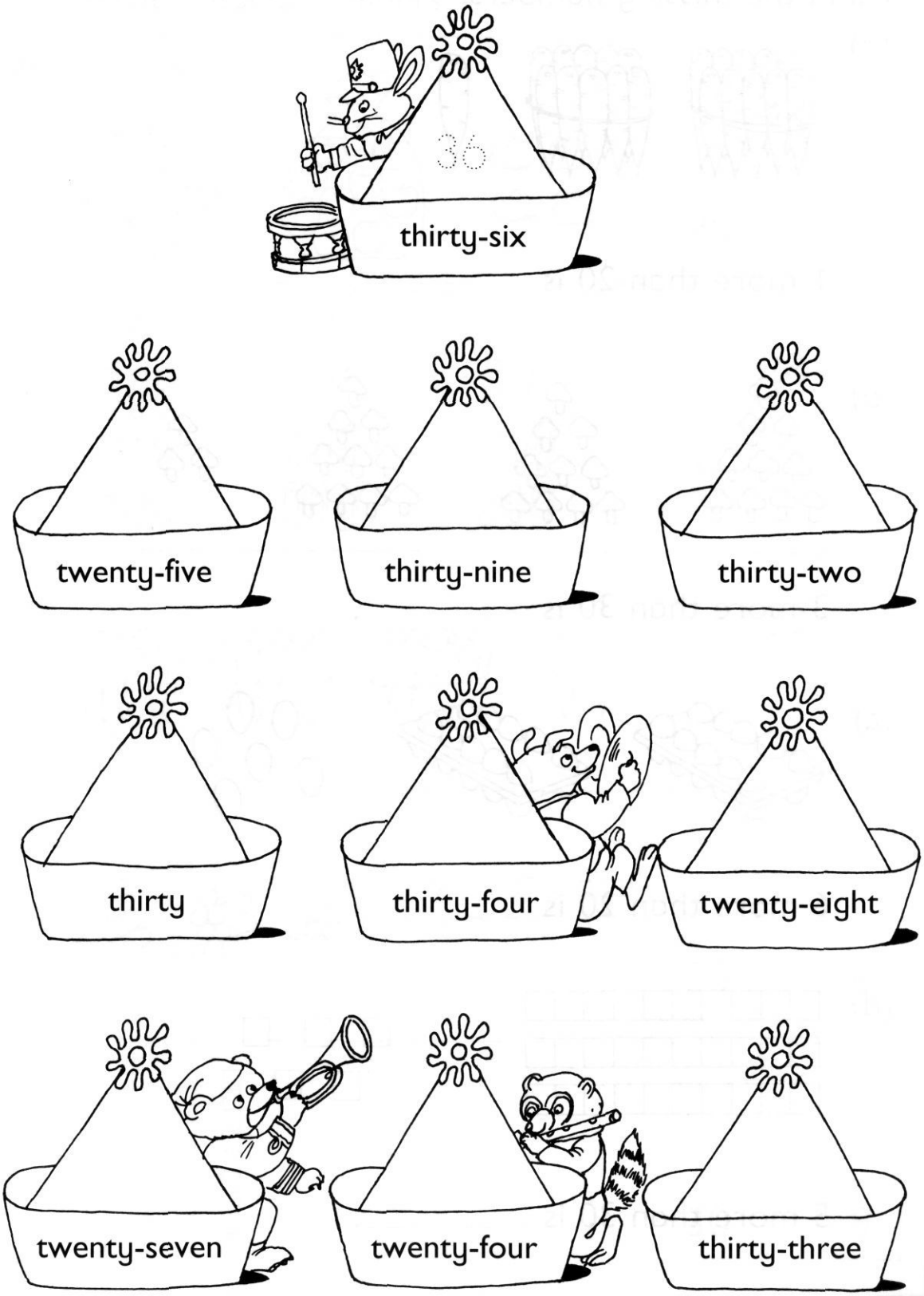

Write the numbers.

EXERCISE 12

1. Fill in the missing numbers.

(a)

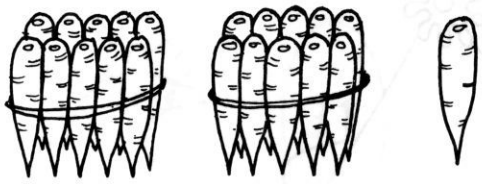

1 more than 20 is _____.

(b)

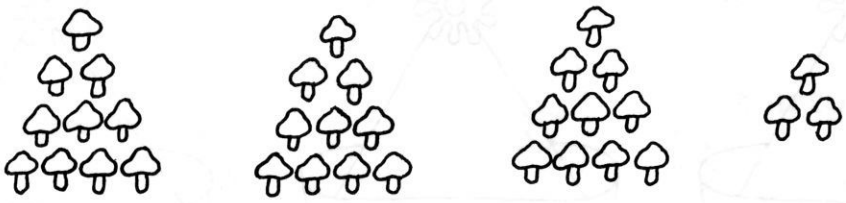

3 more than 30 is _____.

(c)

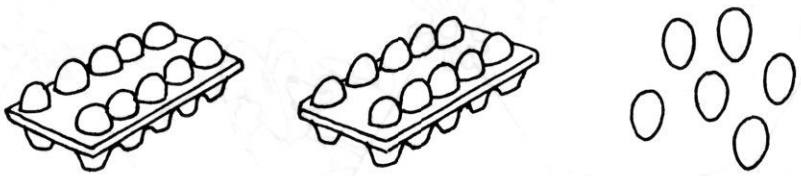

6 more than 20 is _____.

(d)

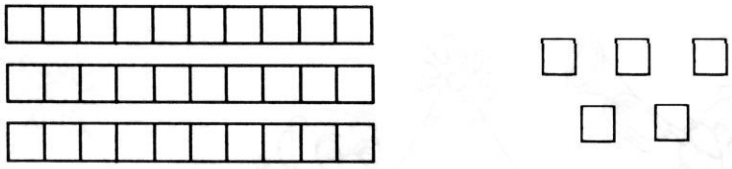

5 more than 30 is _____.

EXERCISE 13

1. Fill in the missing numbers.

(a)

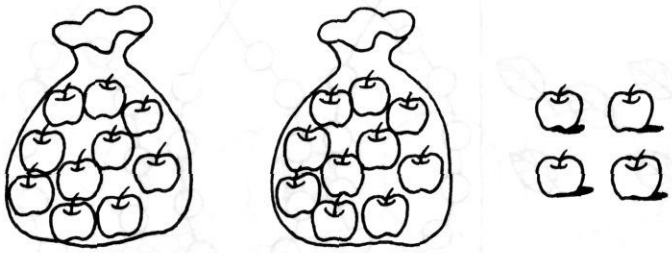

24

20 ☐

(b)

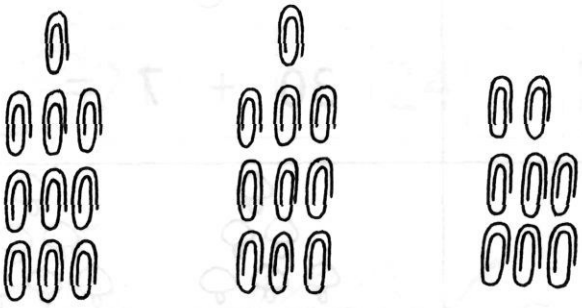

28

20 ☐

(c)

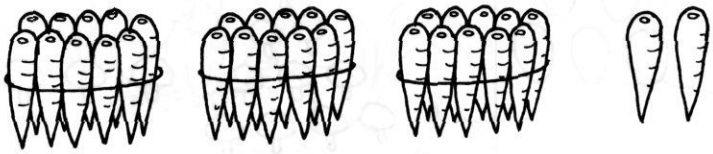

32

☐ 2

(d)

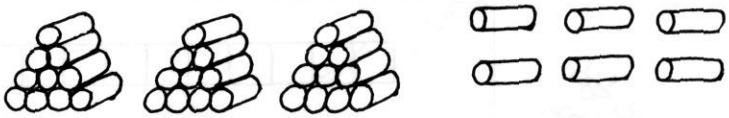

☐

30 6

(e)

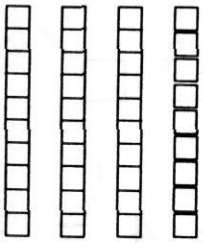

☐

30 9

2. Fill in the missing numbers.

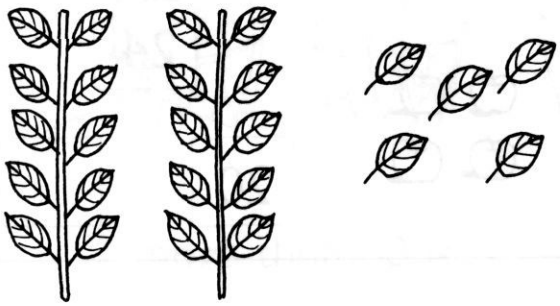

20 + 5 = ☐

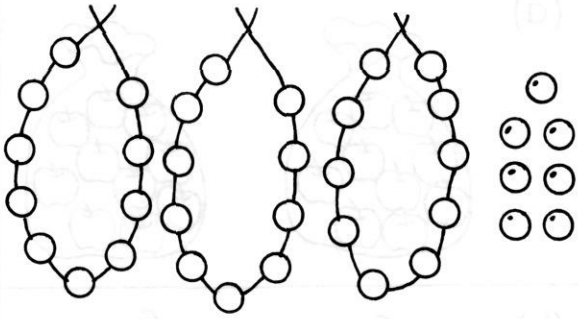

30 + 7 = ☐

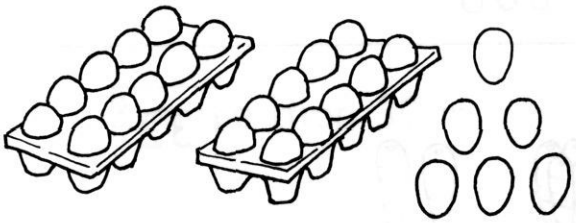

20 + ☐ = 26

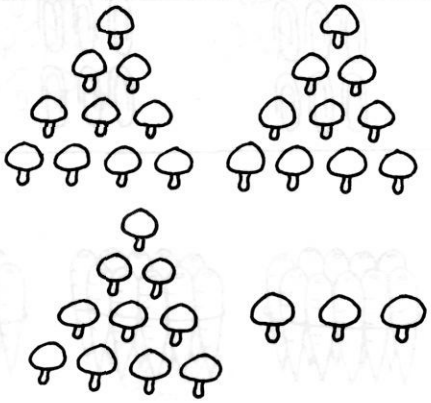

30 + ☐ = 33

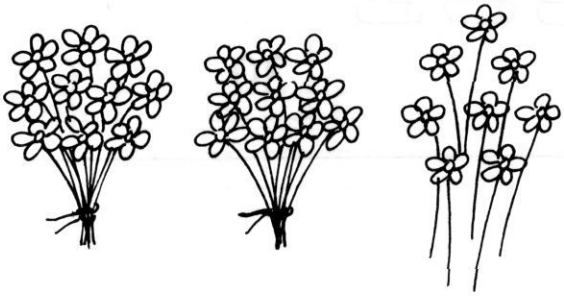

☐ + 8 = 28

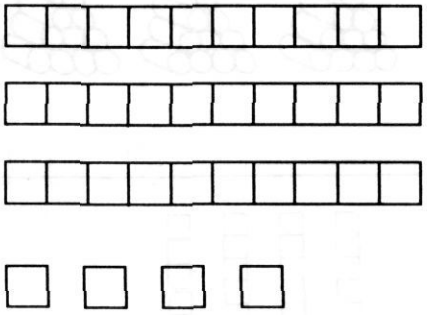

☐ + 4 = 34

EXERCISE 14

1. Fill in the missing numbers.

(a)

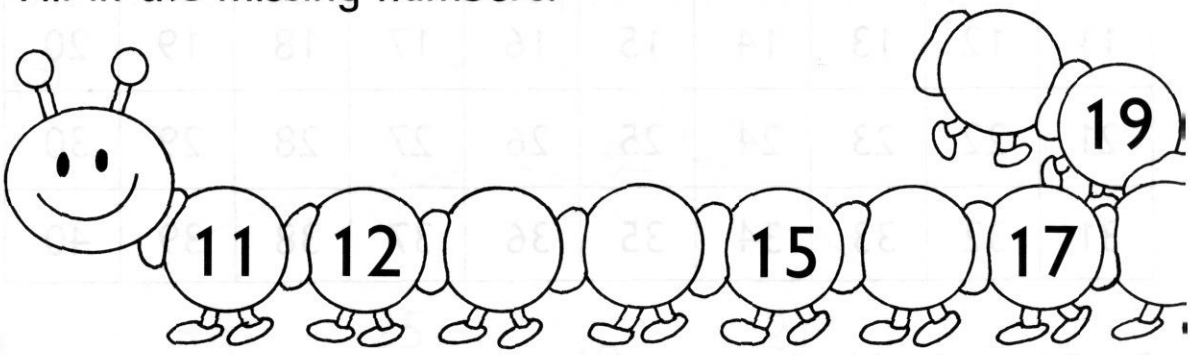

(b)

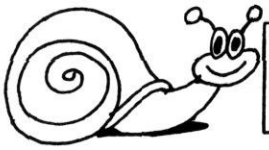

21			24		26	27			30

(c)

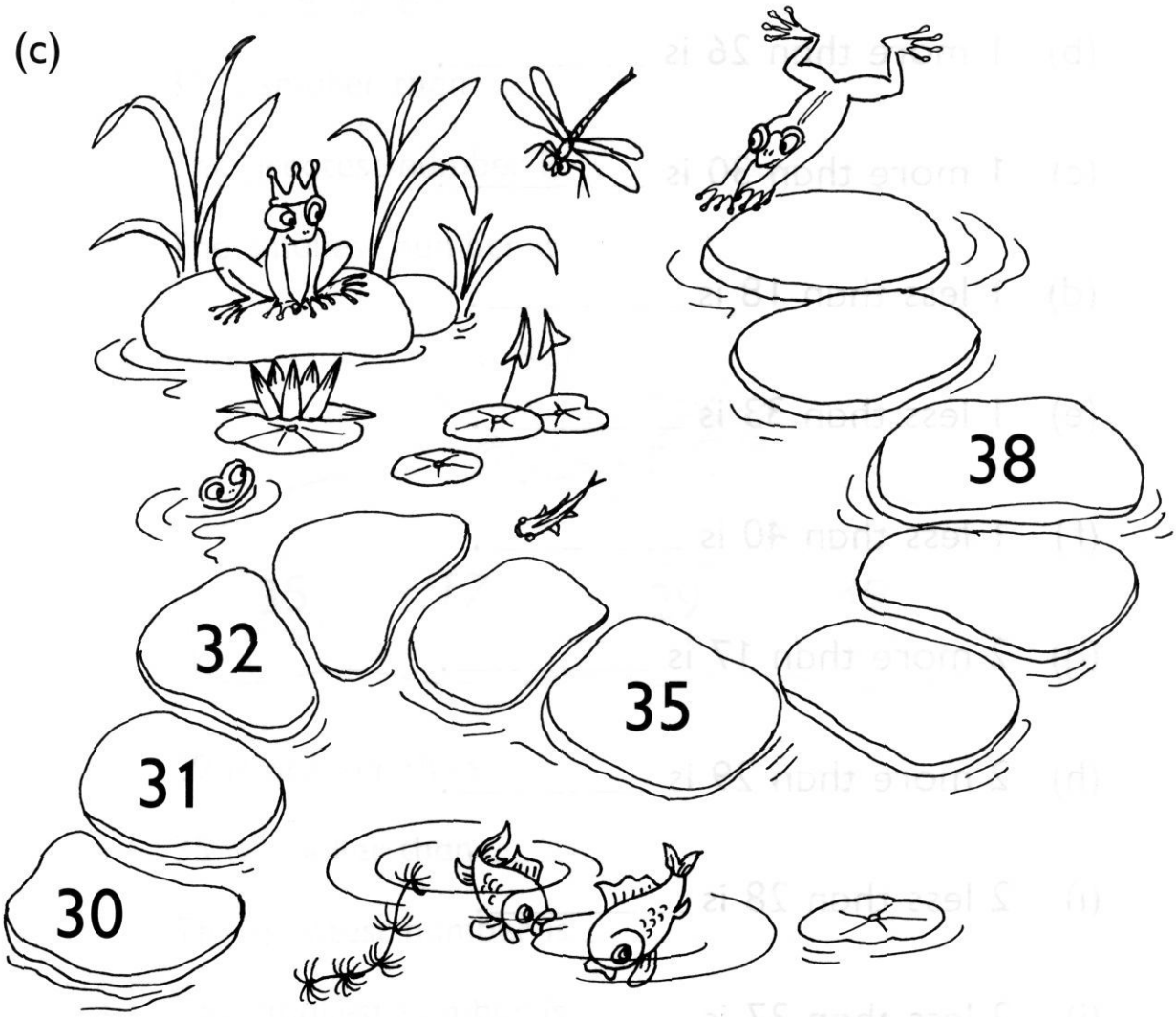

1	2	3	4	5	6	7	8	9	10
11	12	13	14	15	16	17	18	19	20
21	22	23	24	25	26	27	28	29	30
31	32	33	34	35	36	37	38	39	40

2. Fill in the blanks.

(a) 1 more than 15 is _____.

(b) 1 more than 26 is _____.

(c) 1 more than 30 is _____.

(d) 1 less than 18 is _____.

(e) 1 less than 33 is _____.

(f) 1 less than 40 is _____.

(g) 2 more than 17 is _____.

(h) 2 more than 29 is _____.

(i) 2 less than 28 is _____.

(j) 2 less than 37 is _____.